7. Metric Measures

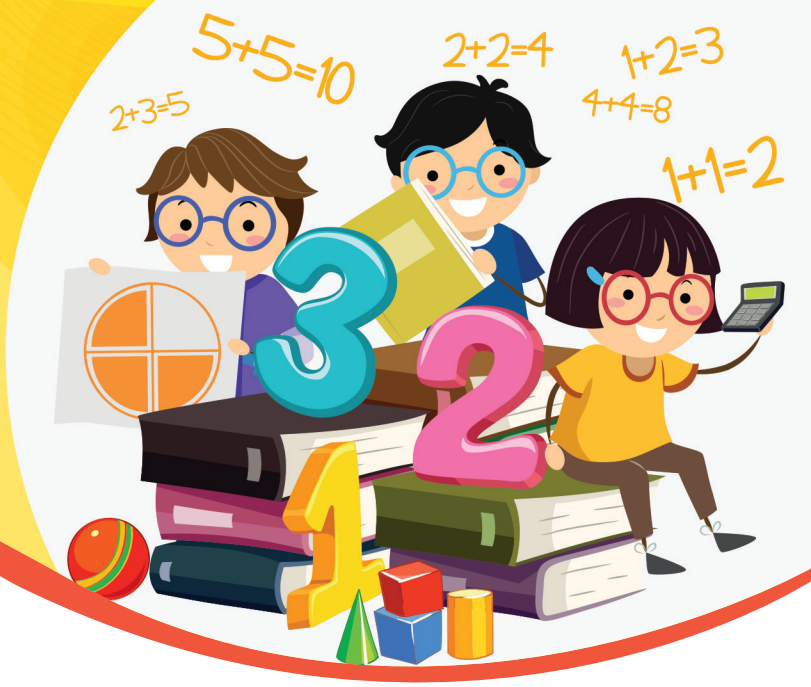

Q1.

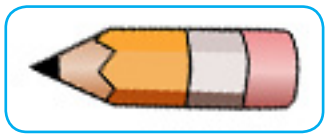

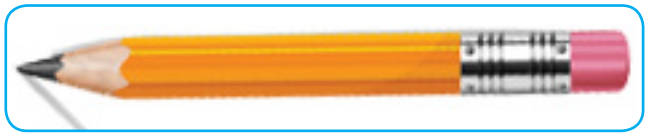

Tick the longer pencil.

Q2.

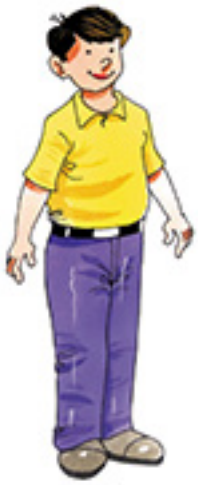

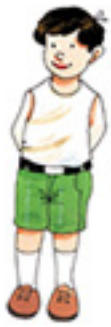

Who is taller, Varun or Shyam?

Varun Shyam

Answer: _____

Copyright © 2017 Macmillan Publishers India Private Limited. All rights reserved.

Q3.

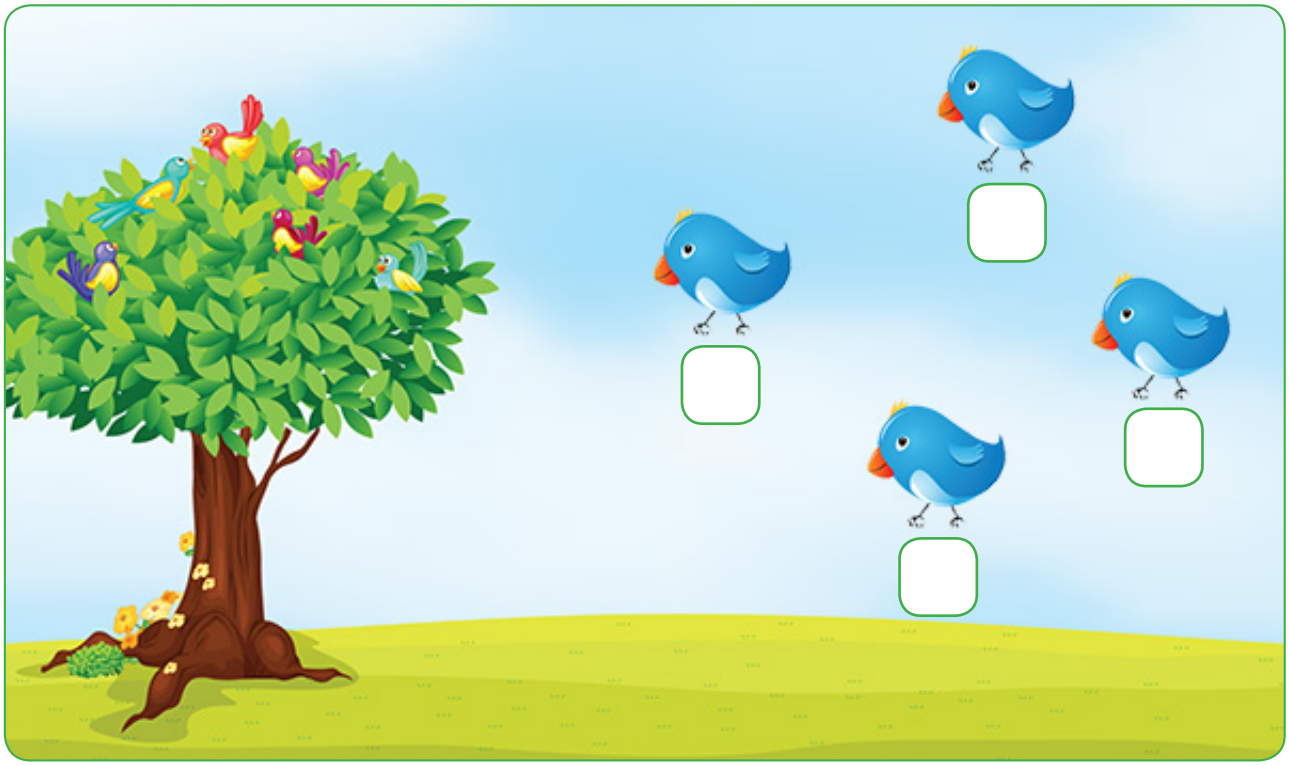

Tick the bird nearest to the tree.

Q4.

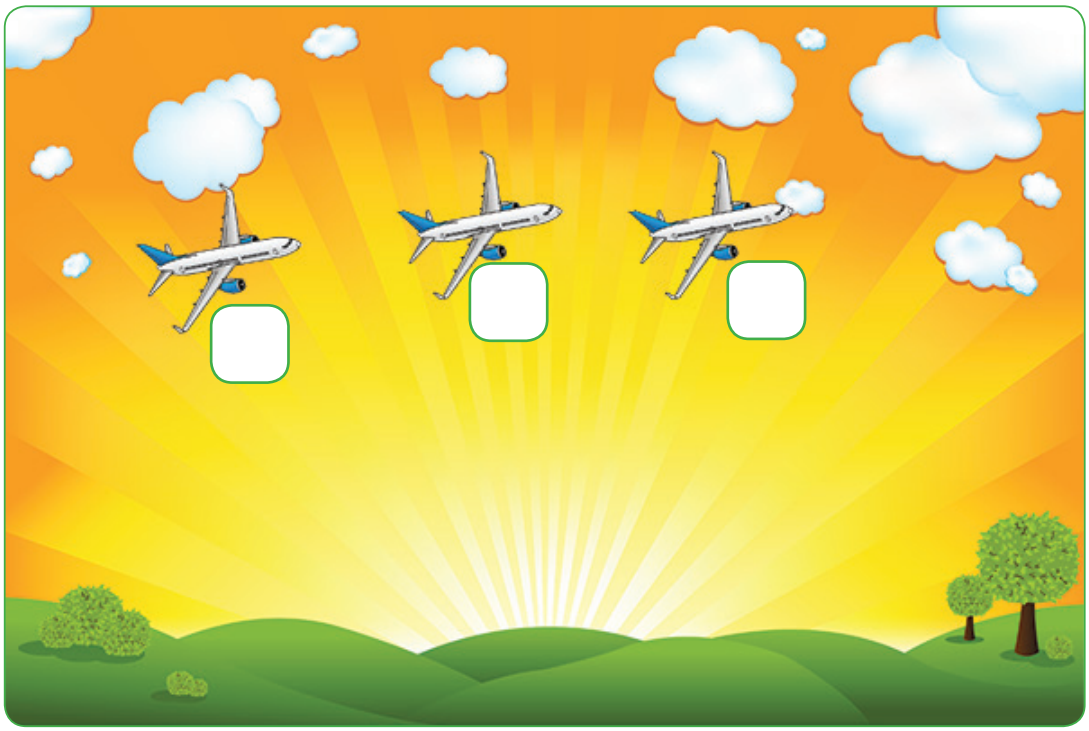

Write the number in the box against each aeroplane to show how high each one is flying.

1 – High, 2 – Higher, 3- Highest

Copyright © 2017 Macmillan Publishers India Private Limited. All rights reserved.

Q5. Tick the correct name of the given older forms of measurement:

Picture	Form of measurement
a. 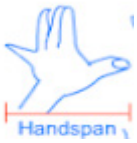	Footspan ☐ FIngerspan ☐ Handspan ☐
b. 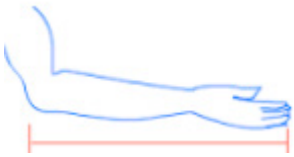	Cubit ☐ Armspan ☐ Handspan ☐
c. 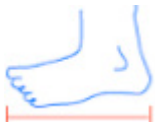	Footspan ☐ Legspan ☐ Cubit ☐

Q6. One of the pictures appears to be incorrect. Compare the weights of the objects and tick the correct picture.

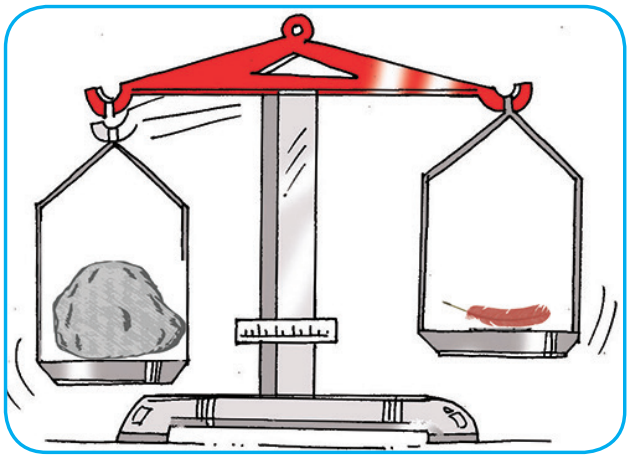

☐

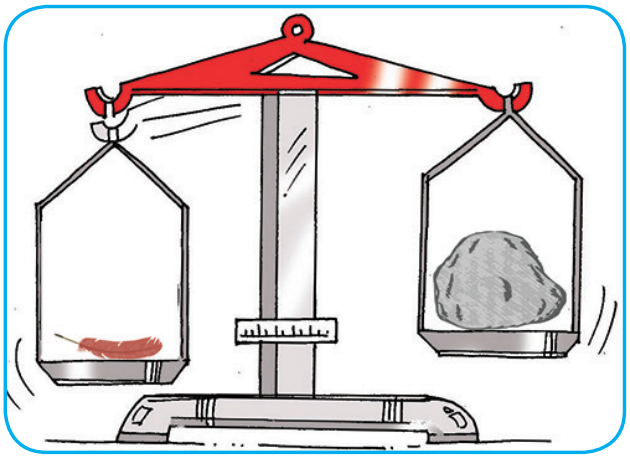

☐

Copyright © 2017 Macmillan Publishers India Private Limited. All rights reserved.

Q7. Compare the weight of the given objects and put the correct sign <, > or =.

a.

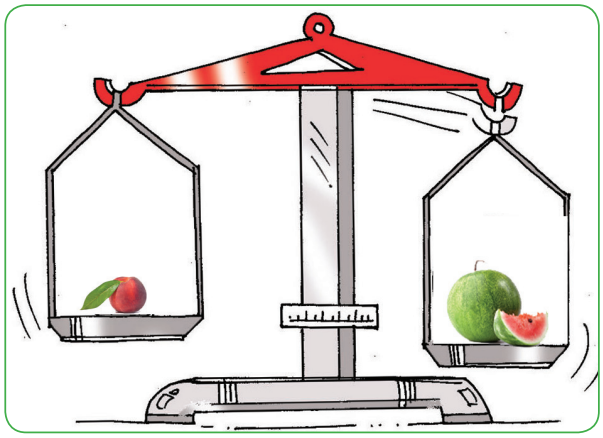

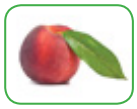

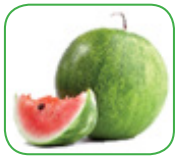

b.

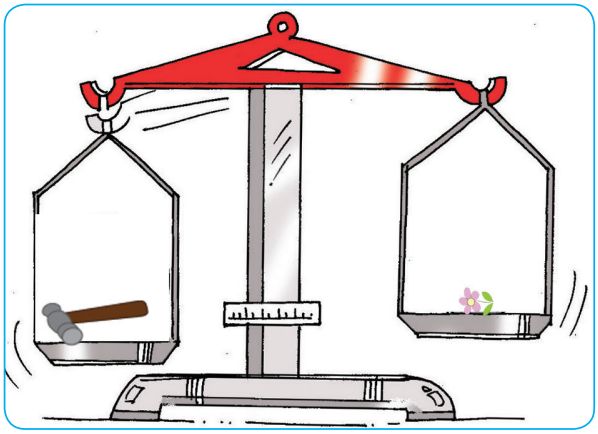

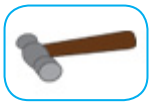

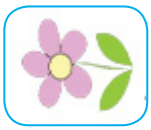

c.

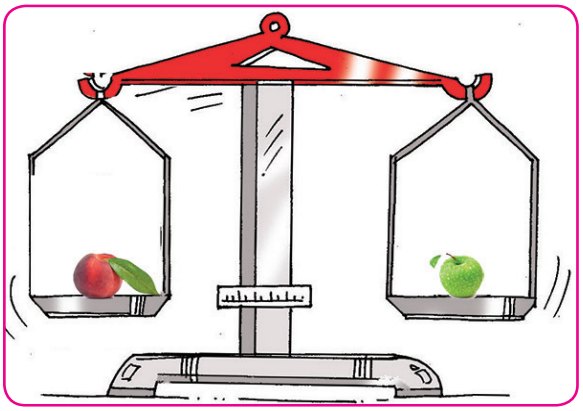

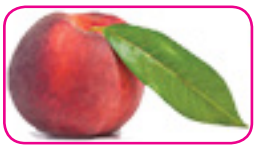

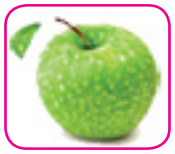

Copyright © 2017 Macmillan Publishers India Private Limited. All rights reserved.

Q8.

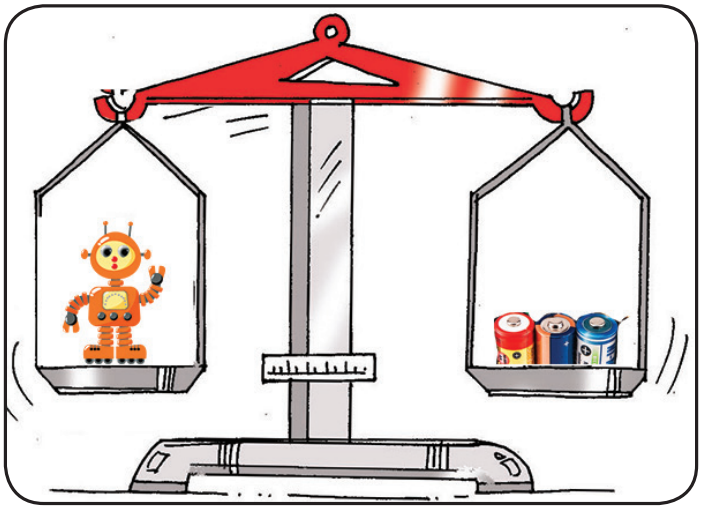

Find the weight of one robot.

1 robot = _____ batteries

Q9.

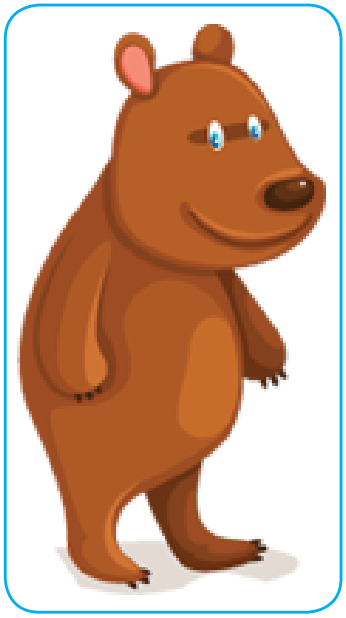

On a scale of 1 to 3, mark the pandas as heavy, heavier or heaviest.

1– Heavy

2 – Heavier

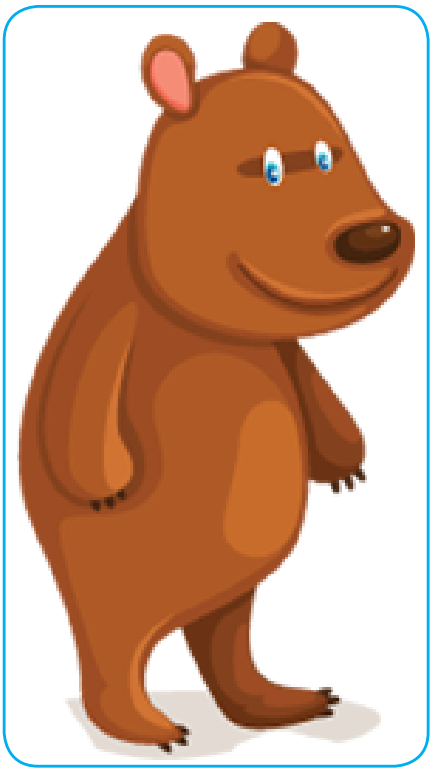

3– Heaviest

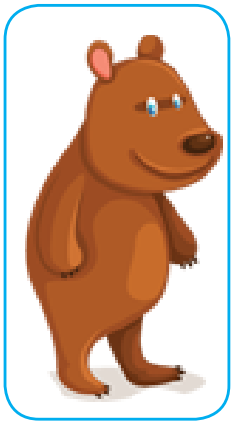

Copyright © 2017 Macmillan Publishers India Private Limited. All rights reserved.

Q10. Estimate and write 'L' if it would weigh less than 1 Kg and 'M' if more than 1kg.

a. A bunch of three roses ☐

b. A box of iron nails ☐

c. Your pencil box ☐

d. The blackboard ☐

Q11. Measure the length of your desk using your pencil.

Answer: Length of the table = _____ pencils

Q12. Fill in the blanks using the words given in the box:

Morning	Night	Afternoon	Evening

a. I take bath in the _____.

b. We eat dinner at _____.

c. I get down from the school bus in the _____.

d. I play with my friends in the _____.

Q13. Which of these tasks can you do faster? Make a for the task which will take less time to finish.

a. Taking bath ☐ or Brushing your teeth ☐

b. Counting 1 to 10 ☐ or Reading a story ☐

Q14.

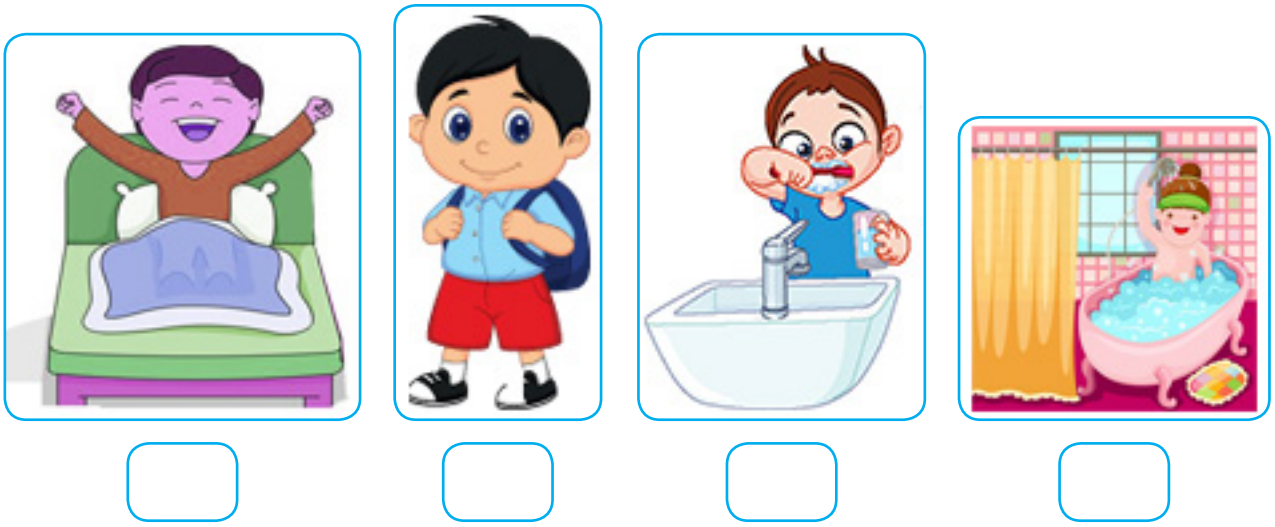

Arrange the events in sequence by putting 1, 2, 3, 4 in the boxes given below each.

Copyright © 2017 Macmillan Publishers India Private Limited. All rights reserved.

Q15.

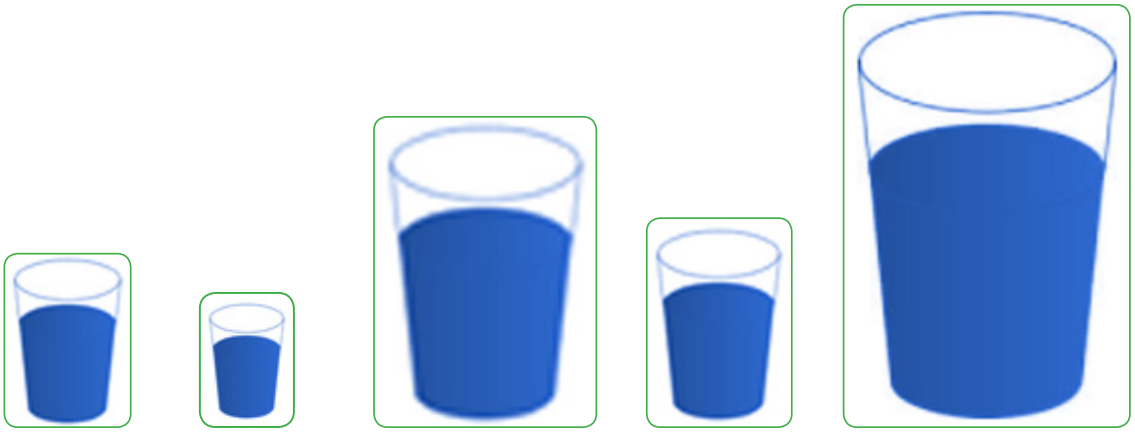

Pick the correct capacity of each glass from the box given below and write it below each glass:

1000mL	500mL	250mL	750mL	100mL

ml ml ml ml ml

Copyright © 2017 Macmillan Publishers India Private Limited. All rights reserved.

Answers

1.

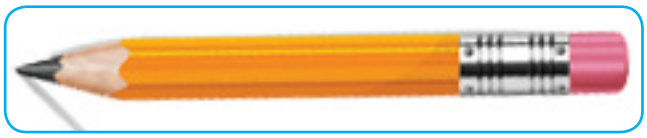

2. Varun

3.

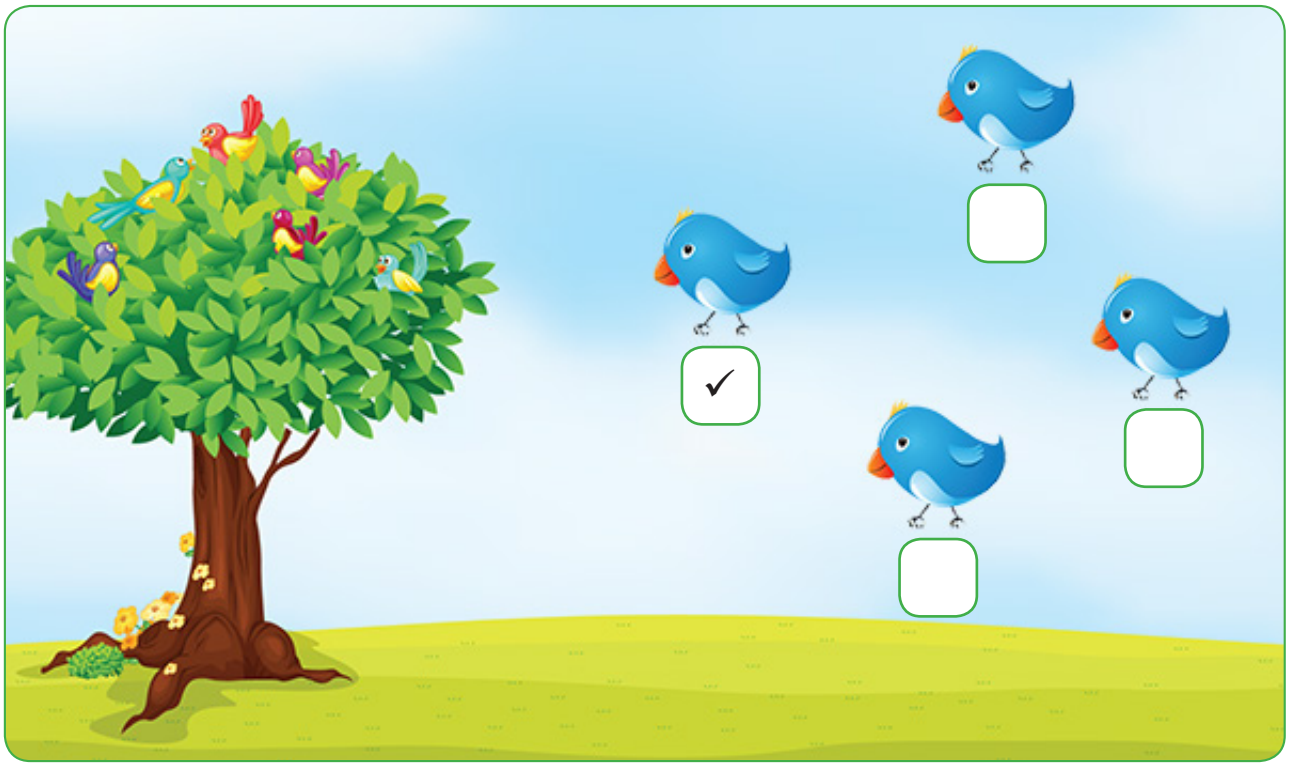

Copyright © 2017 Macmillan Publishers India Private Limited. All rights reserved.

4.

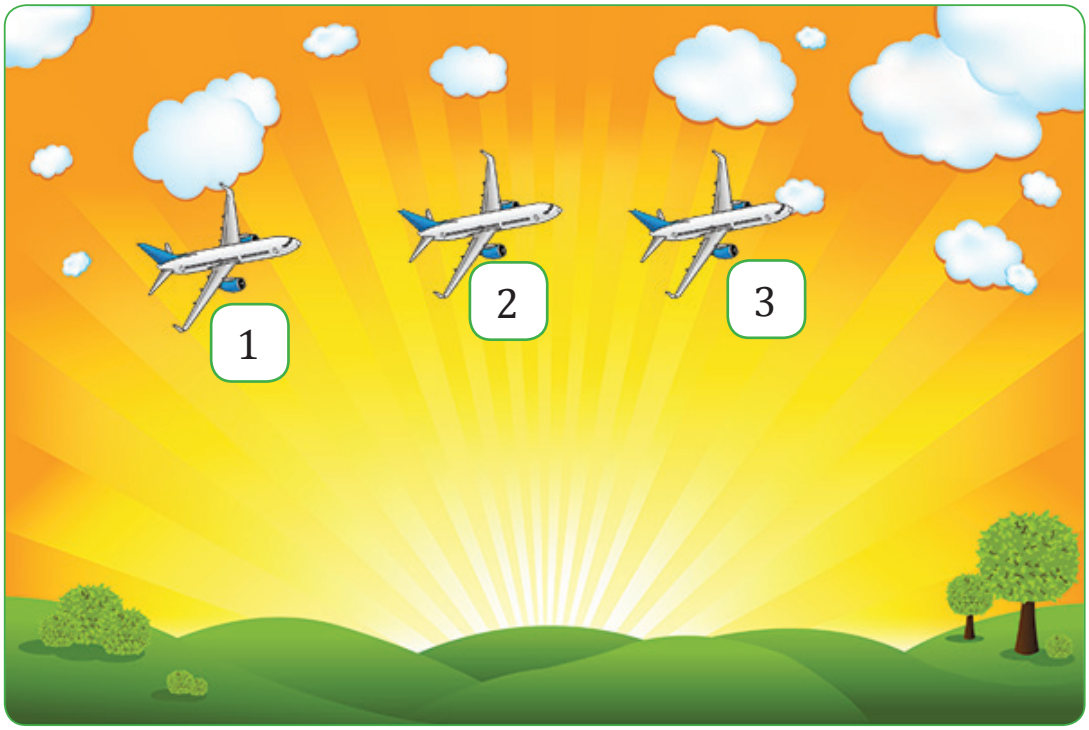

5.

Picture	Form of measurement
a. 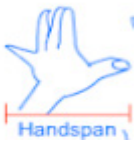	Footspan ☐ FIngerspan ☐ Handspan ☑
b. 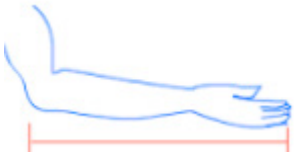	Cubit ☐ Armspan ☑ Handspan ☐
c. 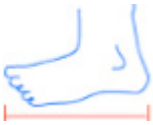	Footspan ☑ Legspan ☐ Cubit ☐

Copyright © 2017 Macmillan Publishers India Private Limited. All rights reserved.

6.

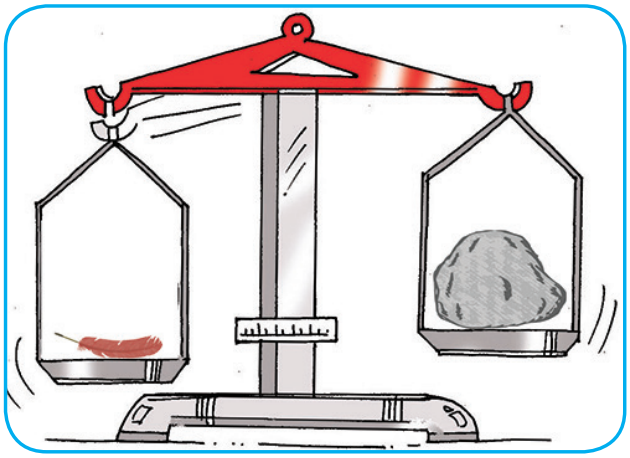

✓

7. A. <

   B. >

   C. =

8. 3 batteries

9. 2, 3, 1

10.

   a. L

   b. M

   c. L

   d. M

12. a. morning

    b. night

    c. afternoon

    d. evening

Copyright © 2017 Macmillan Publishers India Private Limited. All rights reserved.

13. a. Brushing your teeth

    b. Counting 1 to 10

14. 1, 4, 2, 3

15. 250, 100, 750, 500, 1000

Copyright © 2017 Macmillan Publishers India Private Limited. All rights reserved.